Creating Clocks Name:

Draw the hour and minute hand on the clocks so they represent the time shown.

1) 5:15

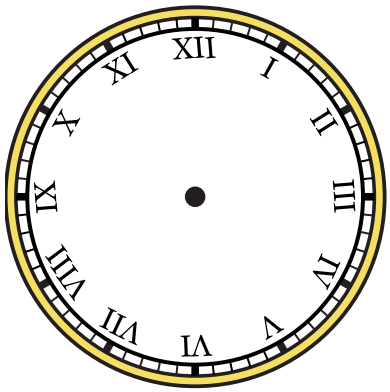

2)

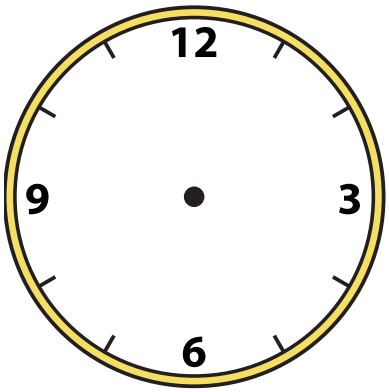

11:30

3) 2:00

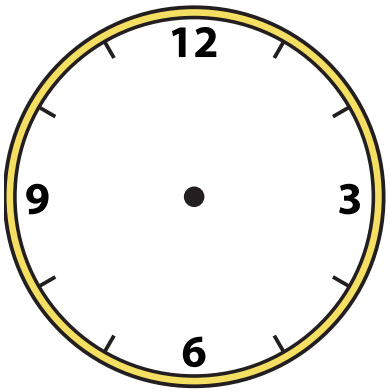

4) 7:00

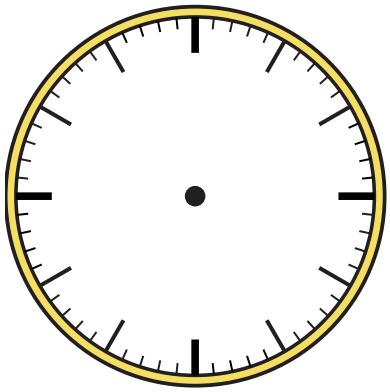

5) 4:30

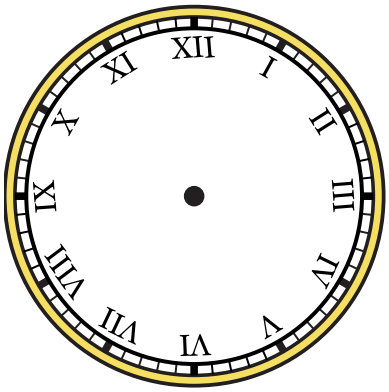

6) 4:45

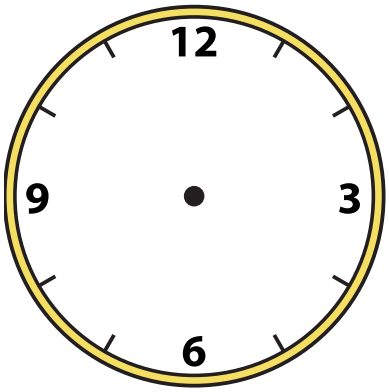

7) 1:45

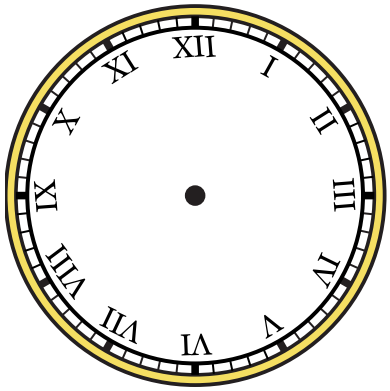

8)

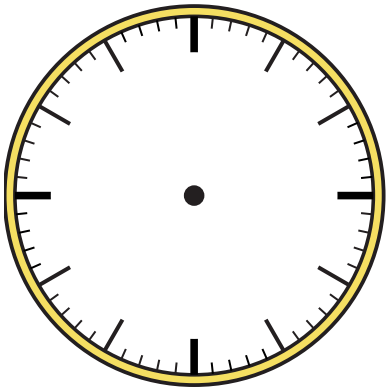

10:15

9) 3:45

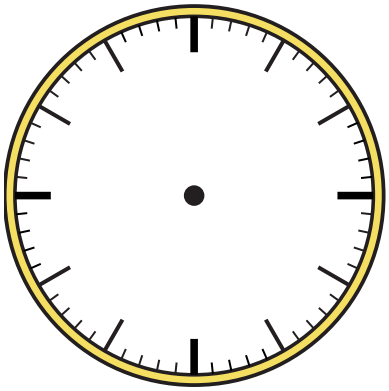

Creating Clocks Name: **Answer Key**

Draw the hour and minute hand on the clocks so they represent the time shown.

1) 5:15

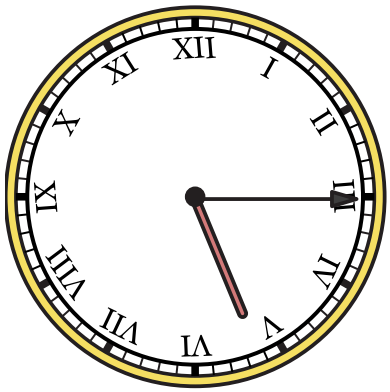

2)

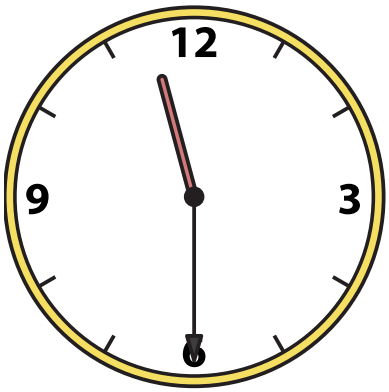

11:30

3) 2:00

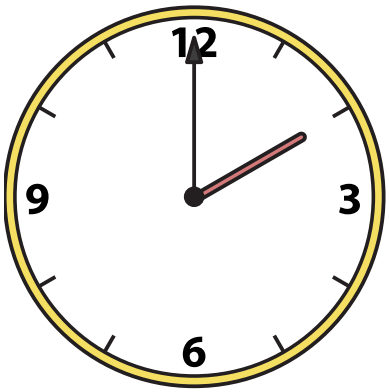

4) 7:00

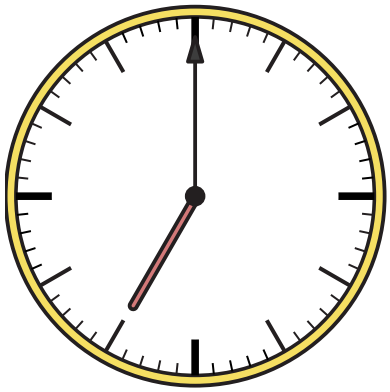

5) 4:30

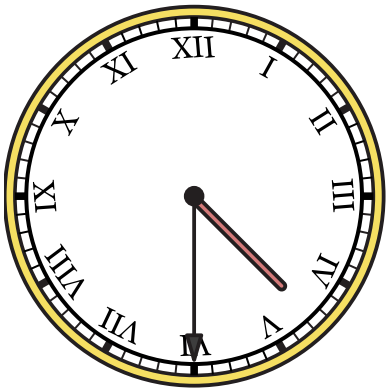

6) 4:45

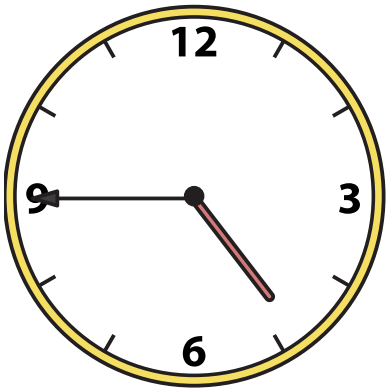

7) 1:45

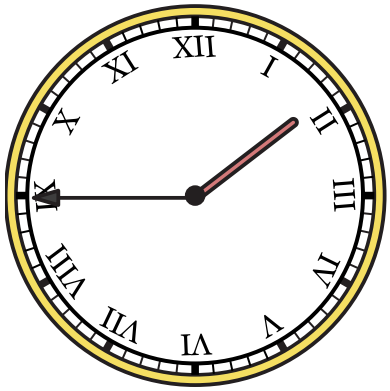

8)

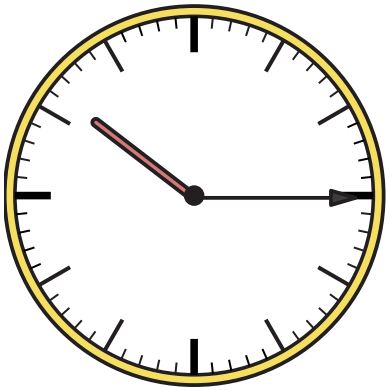

10:15

9) 3:45

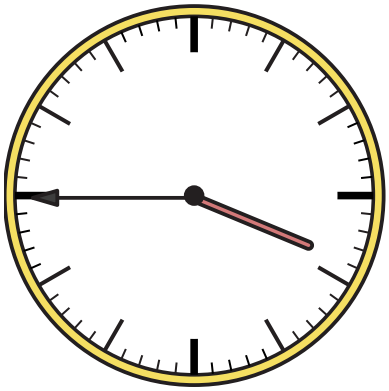